Geometry Name_____ ID: 1

CIRCLES continued...

Date_____ Period____

Find the radius of each by measuring. Use centimeters. Round your answer to the nearest tenth.

1)

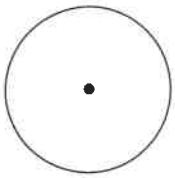

2)

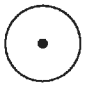

3)

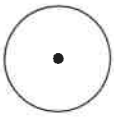

4)

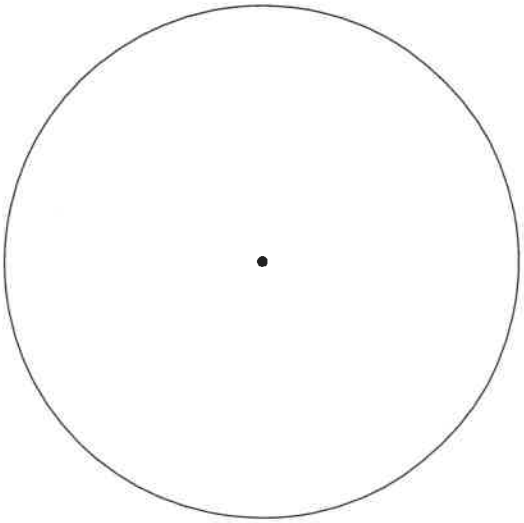

5)

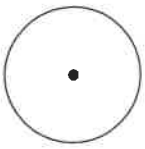

6)

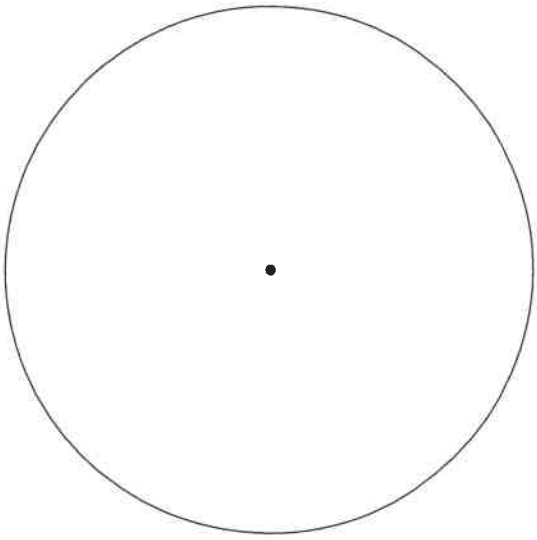

Find the diameter of each by measuring. Use centimeters. Round your answer to the nearest tenth.

7)

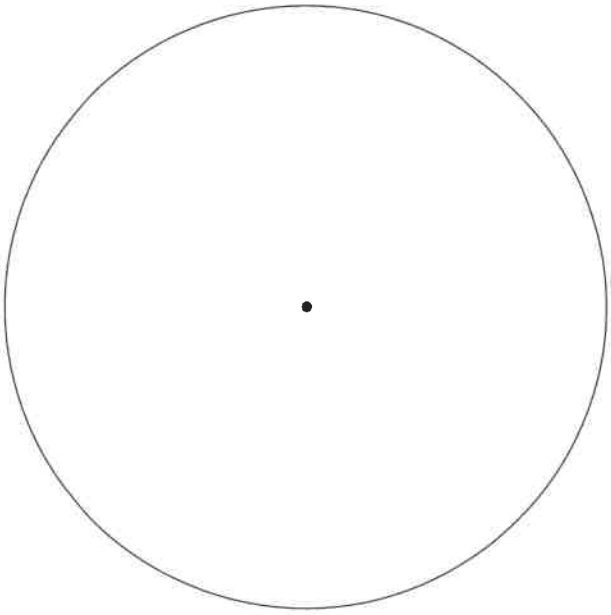

8)

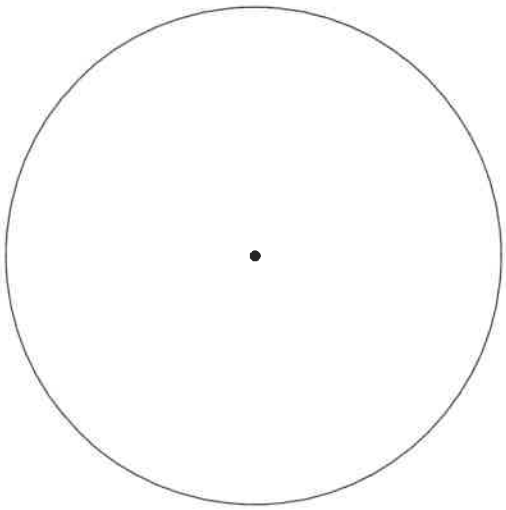

9)

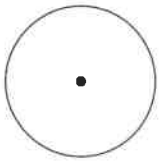

10)

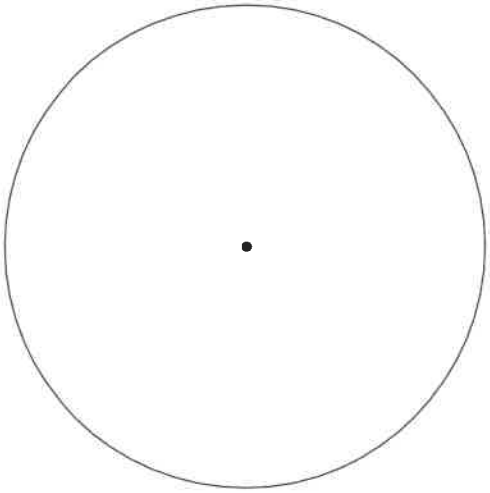

11)

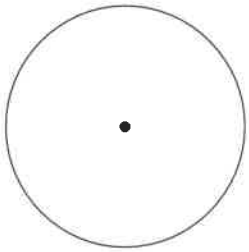

12)

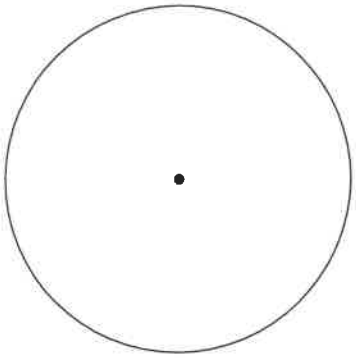

Find the circumference of each by measuring. Use centimeters. Round you measurement to the nearest tenth. Round your answer to the nearest tenth.

13)

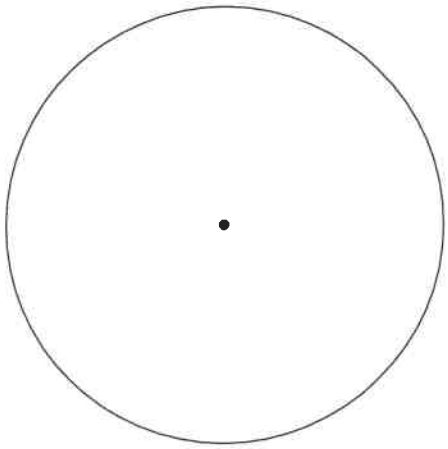

14)

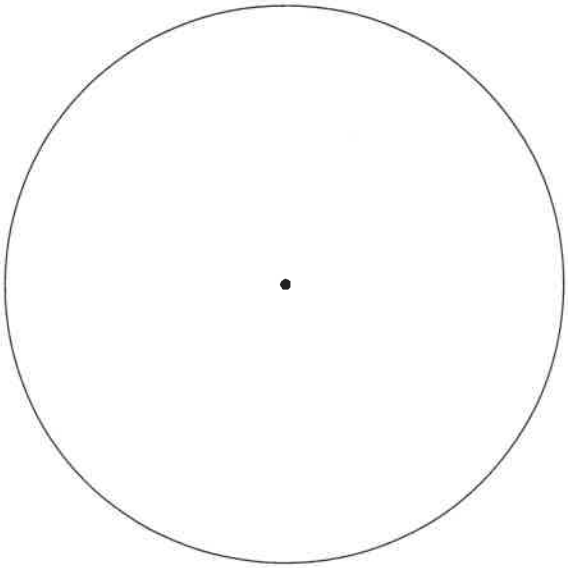

15)

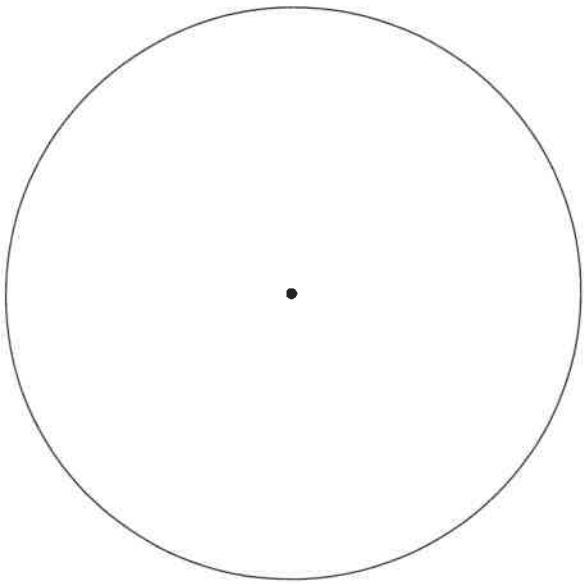

16)

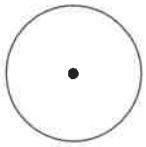

17)

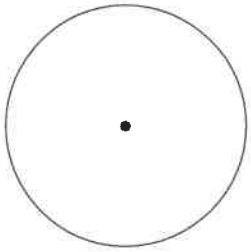

Find the area of each by measuring. Use centimeters. Round you measurement to the nearest tenth. Round your answer to the nearest tenth.

18)

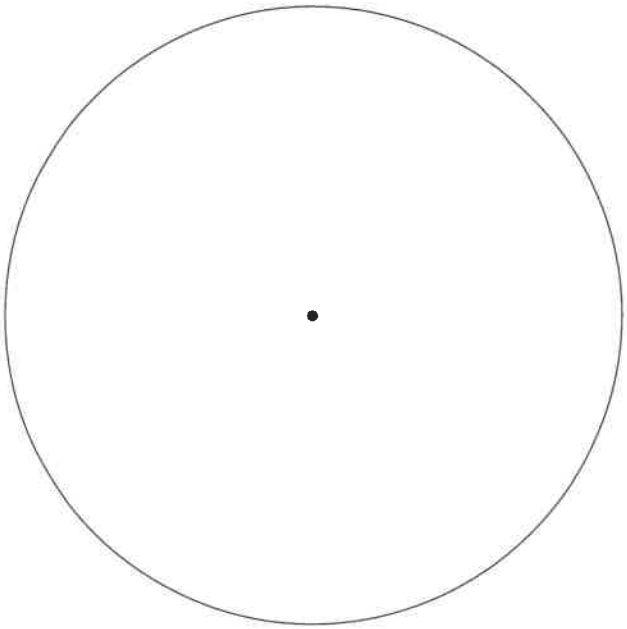

19)

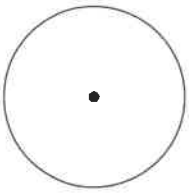

20)

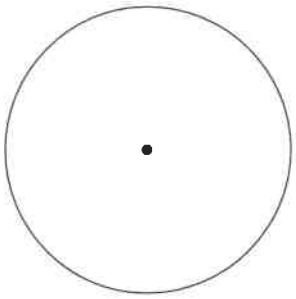

21)

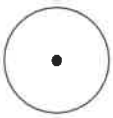

22)

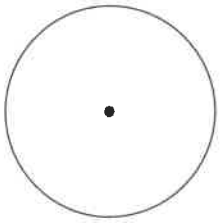